This jug holds 12 litres of water. Tortoise number one drank half of the water from this jug. How much did he drink? ½ of 12 litres 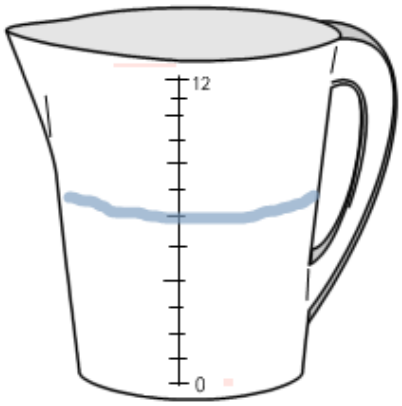	This jug holds 12 litres of water. A tortoise has left 1/4 of the water. How much water is left? 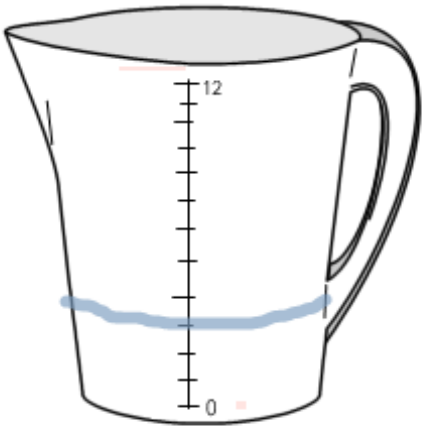
This jug holds 12 litres. Tortoise number 2 drank 3/4 of the water. How much is left? 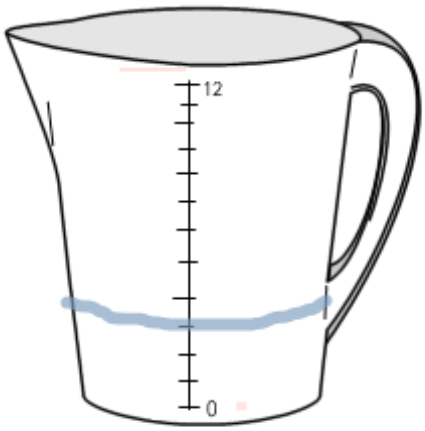	After the tortoise has been fed, 1/3 of this jug is left. How much is left? How much has been drunk? 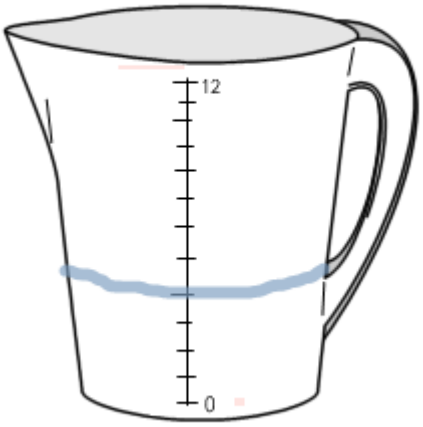

Tortoise number 6 drank half of this jug. How much is left? ½ of 10 litres 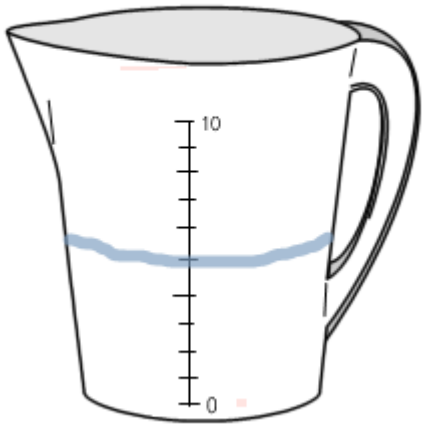	Tortoise number 7 drank three quarters of this 4 litre jug. How much is left? ¼ of 4 litres 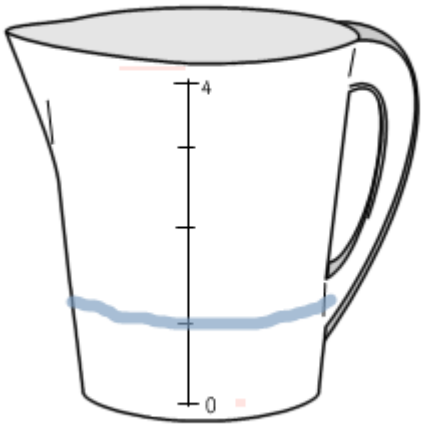
This jug has some water left in it. How many litres are left? 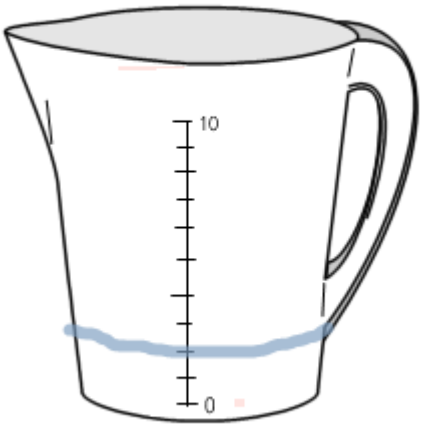	Tortoise number 8 drank half of the water from this jug. How much did it drink? What is half of twenty litres? ½ of 20 litres 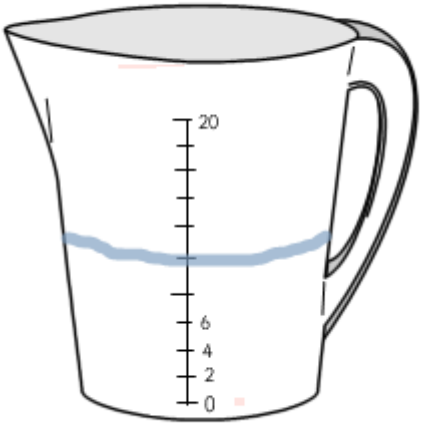